Name: Klasse: Datum:

Raumlage-Rätsel 1.1

Kreuze bei jeder Aufgabe an, an welcher Stelle in der Matrix sich das abgebildete Objekt befindet. Male das zugehörige Feld im Kontrollbild farbig aus!

1

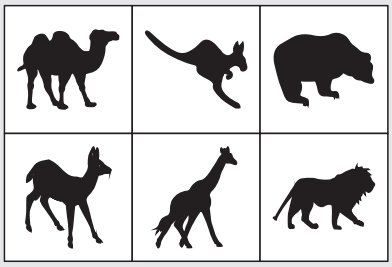

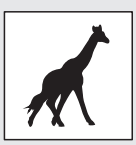

8	10	2
1	7	9

2

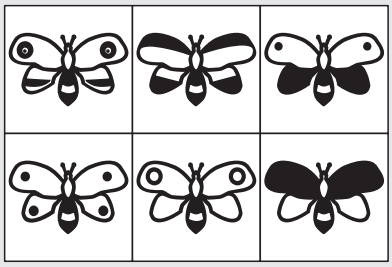

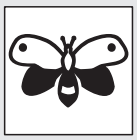

10	7	11
2	1	9

3

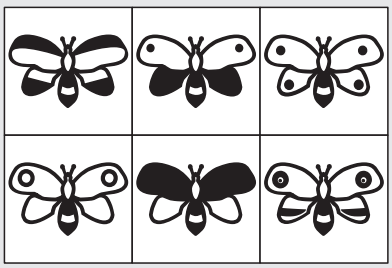

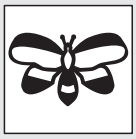

4	3	6
12	11	5

4

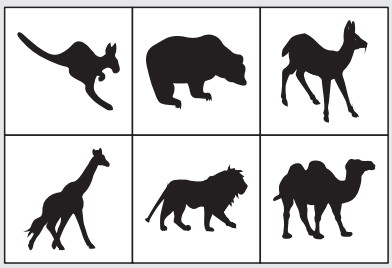

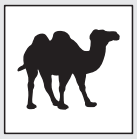

5	3	12
11	4	16

5

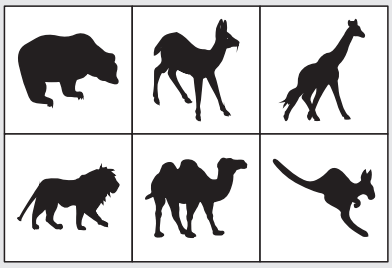

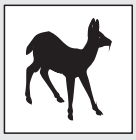

15	13	4
14	3	5

6

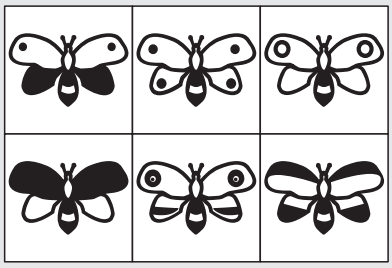

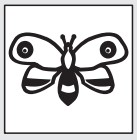

6	4	13
14	15	7

7

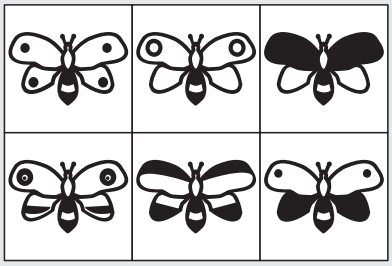

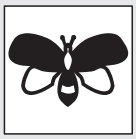

15	7	1
16	2	8

8

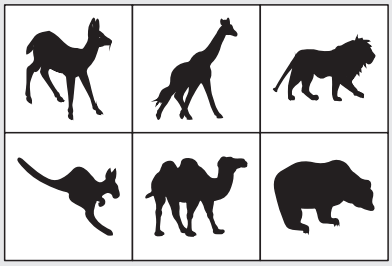

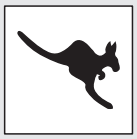

1	13	16
2	8	6

Kontrollbild

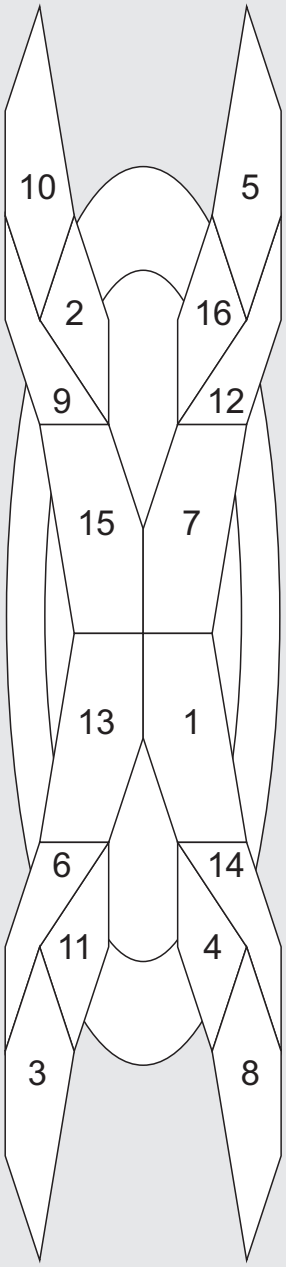

(c) Michael Junga, Braunschweig 2010